PIANO KEYS

Name_____

In the following examples, write the letter name on every other piano key. An example has been done to show you how.

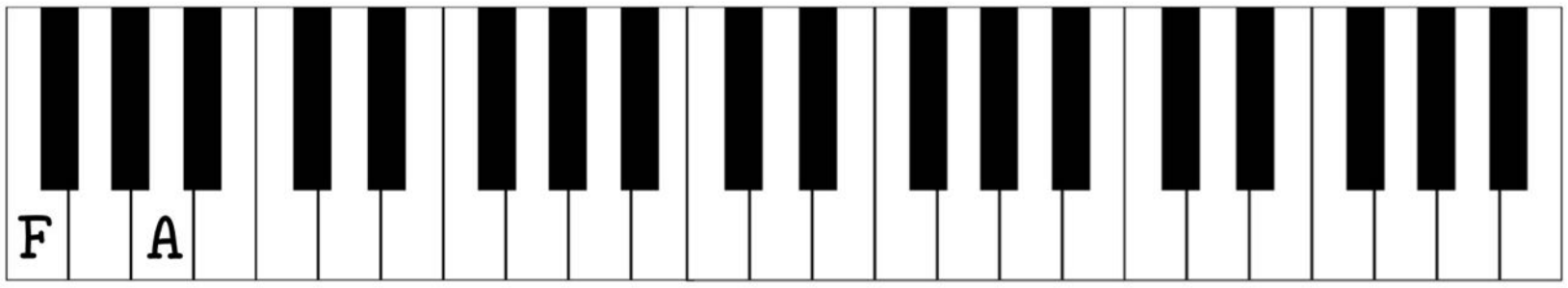

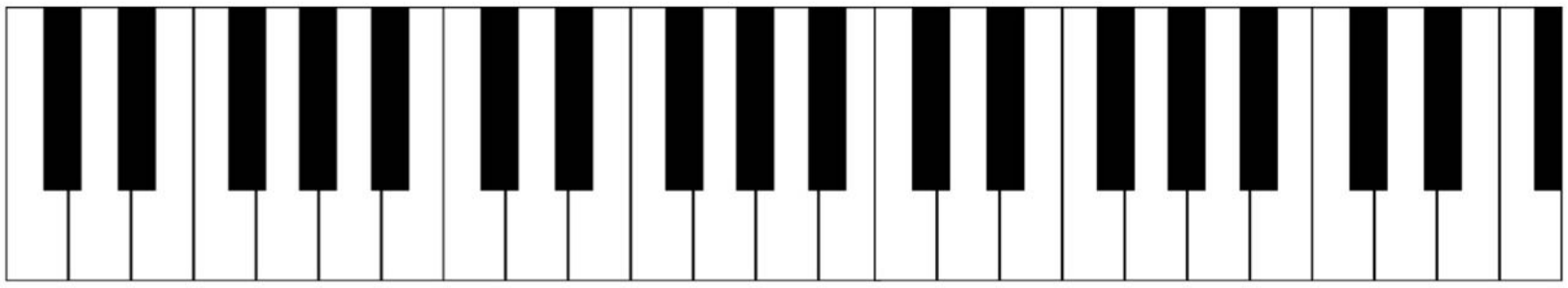

In the following examples, write the letter name on every key marked with an arrow.

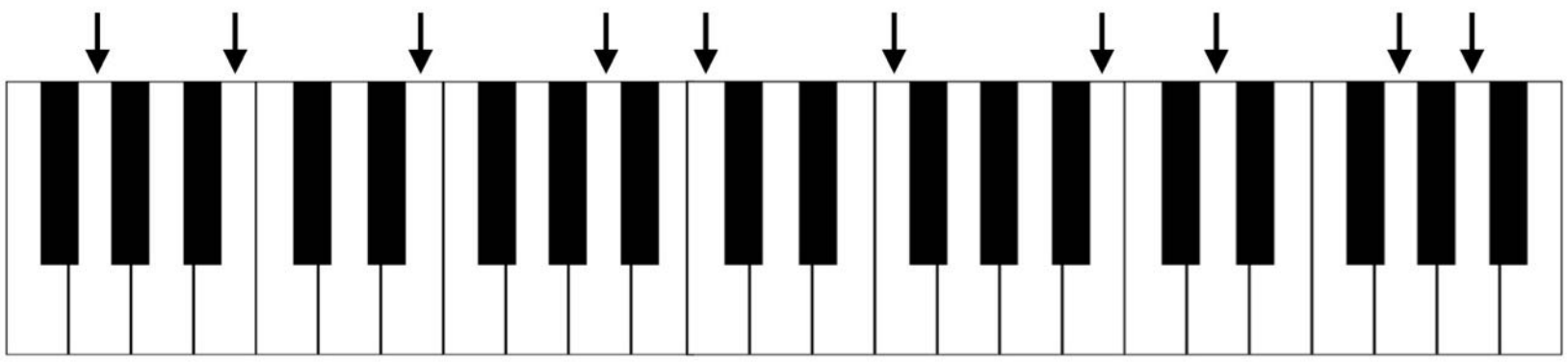

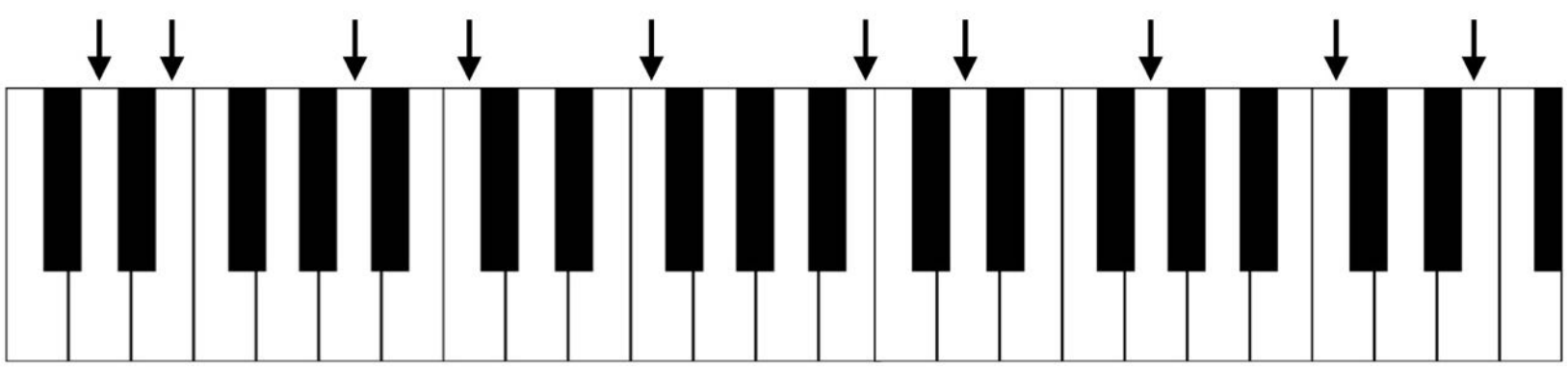

Copyright © 2016 Melody Payne

MAJOR 5-NOTE SCALES

Name_____

Write an X on each piano key of the given MAJOR 5-note scale.
Write the letters of that scale in the boxes. Include accidentals.

E Major

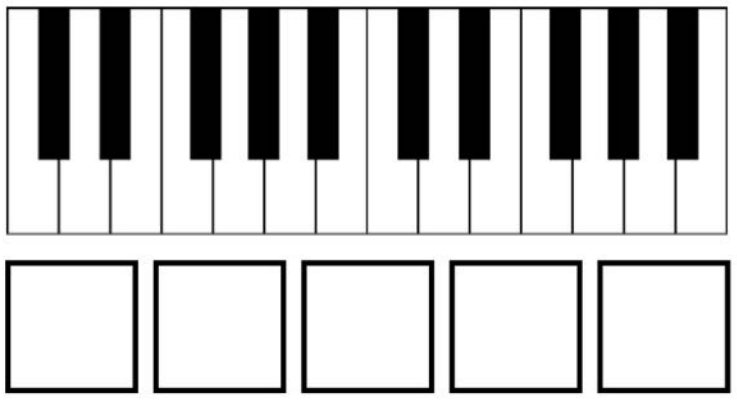

G Major

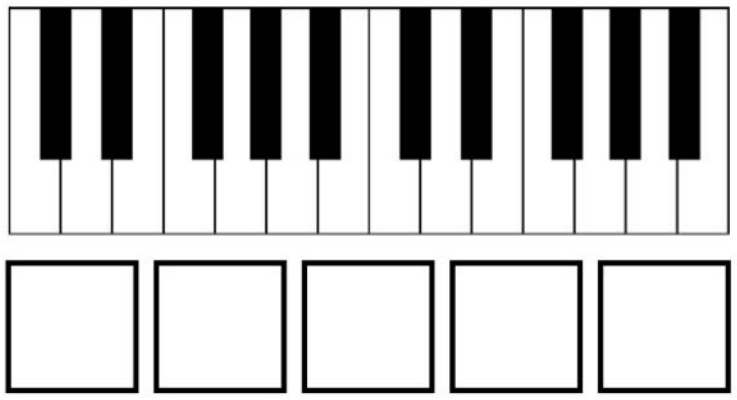

B Major

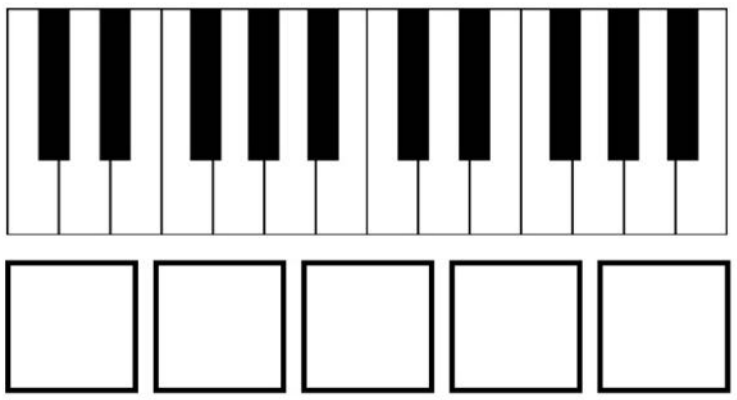

D Major

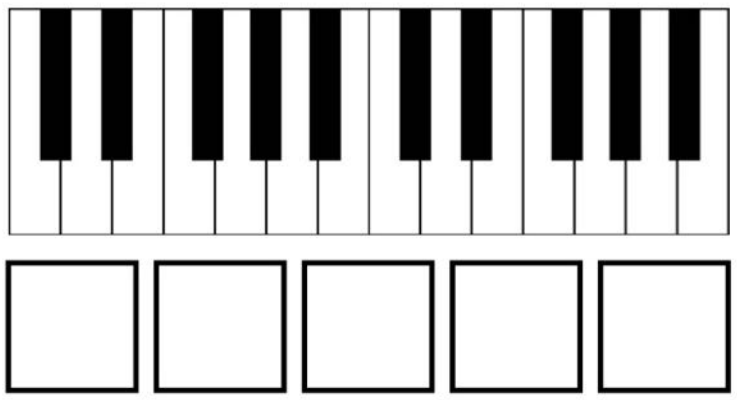

F Major

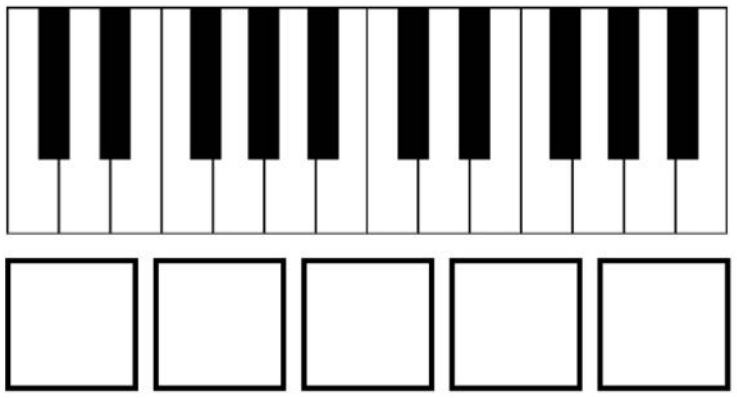

A Major

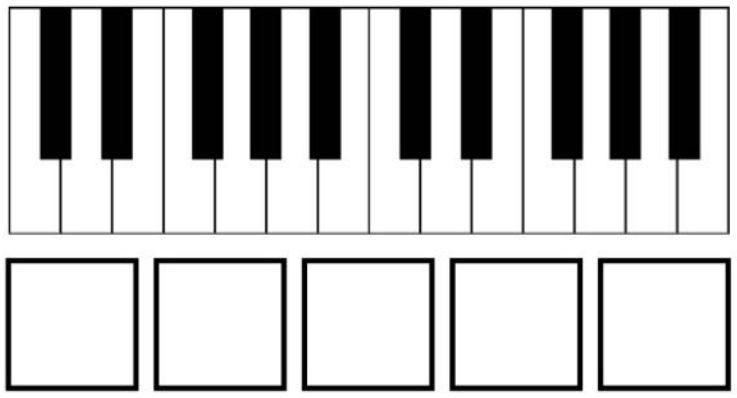

C Major

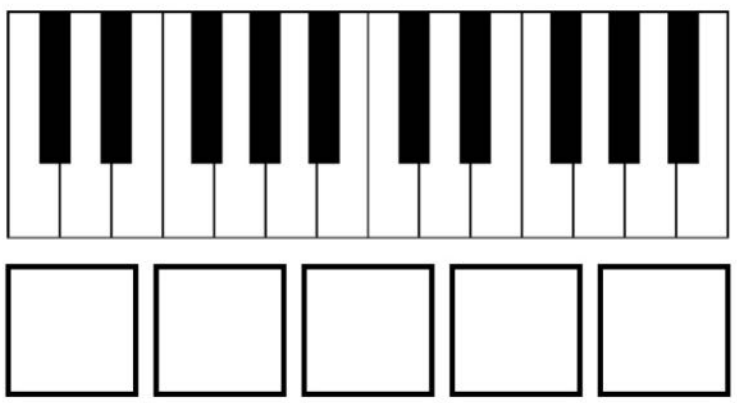

Copyright © 2016 Melody Payne

DRAW THE SYMBOLS

Name_____

Draw each musical symbol in the box.

Treble & Bass Clef	Double Barline	Measures
Barline	Staff	Sharp
Natural	Flat	Time Signature

Copyright © 2016 Melody Payne

DRAW THE SYMBOLS

Name_____

Draw each musical symbol in the box.

Whole Note	Quarter Rest	Half Note
Half Rest	Quarter Note	Eighth Rest
Dotted Half Note	Whole Rest	Eighth Note

Copyright © 2016 Melody Payne

Name: _____ *Date:* _____

Counting

MUSIC THEORY WORKSHEET

1.

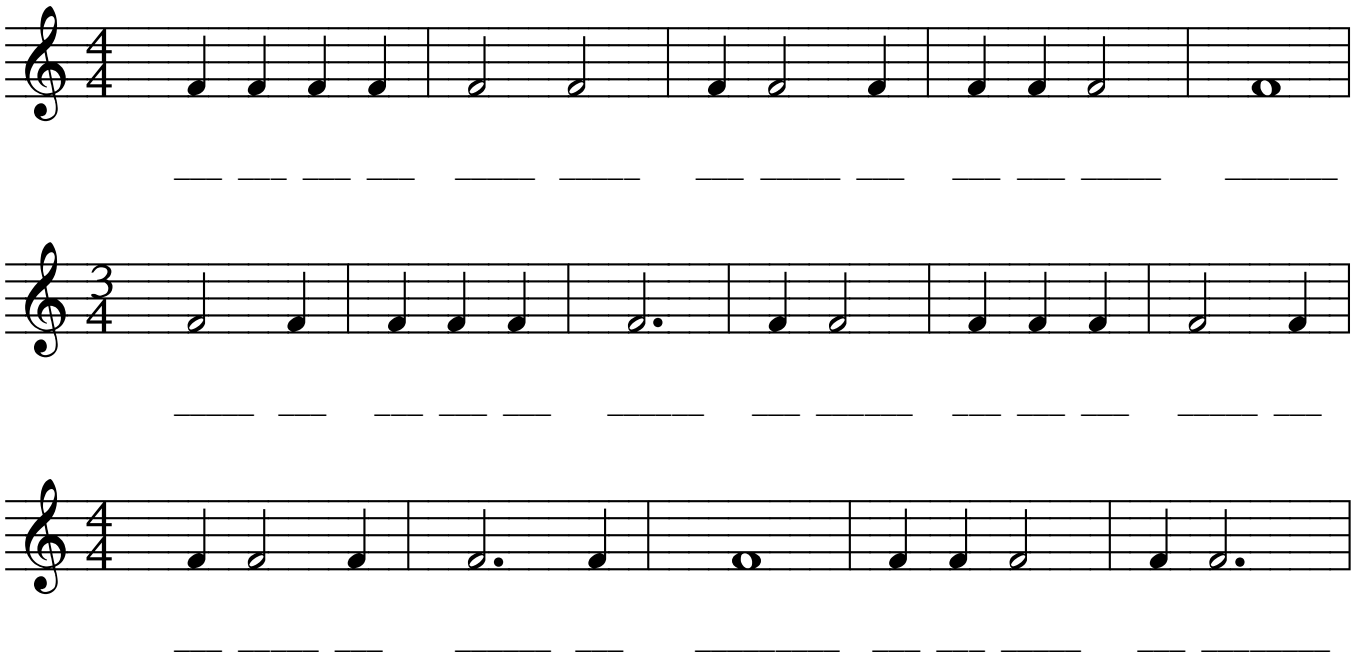

Write the counting under the notes on the lines below.

2.

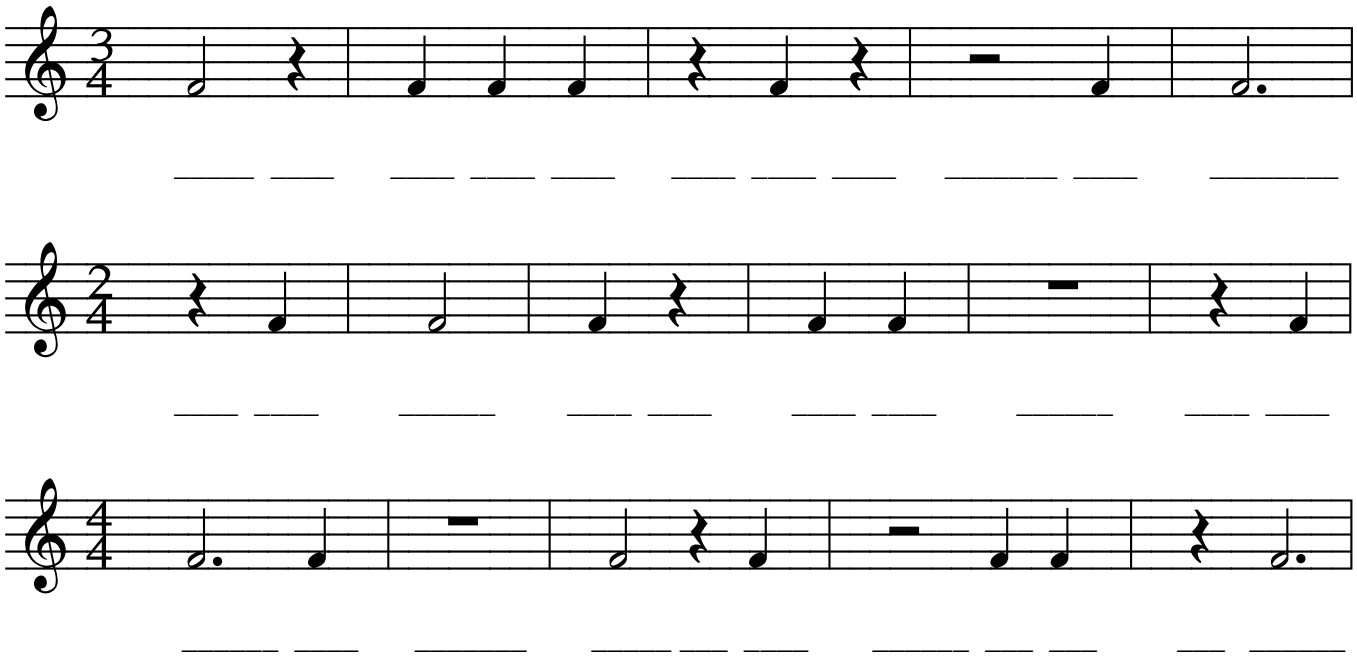

Write the counting under the notes and rests on the lines below.

© 2014 Lacie Bowman | Find more theory worksheets at www.sfzMusicBlog.com.

3. <u>Complete the following worksheet</u>

The Staff - Treble Clef

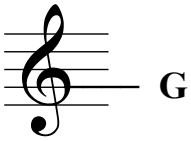

At the beginning of each staff there is a clef. The treble clef (also known as G clef) looks like this:

The treble clef gives establishes a landmark on the note G on the 2nd line of the treble staff.

To draw the treble clef, draw:

the line and tail	the top loop	the left loop	the right loop	the curl
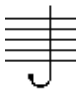	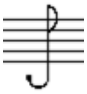	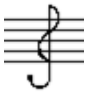	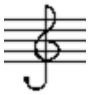	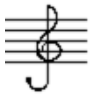
1.	2.	3.	4.	5.

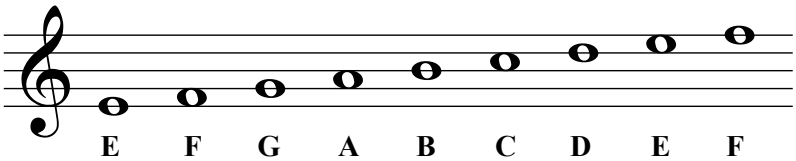

Notes are named after the first sevel letters of the alphabet (A through G).

1.

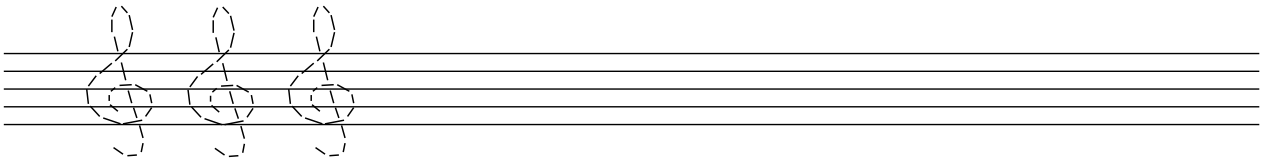

Try drawing the treble clef sign by tracing over the dotted lines. Then draw five more of your own.

2.

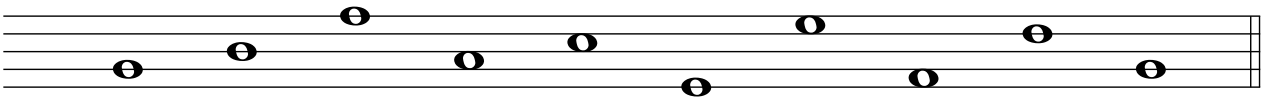

Draw a treble clef at the beginning of the staff. Then write the letter names of each note.

___ ___ ___ ___ ___ ___ ___ ___ ___ ___

3.

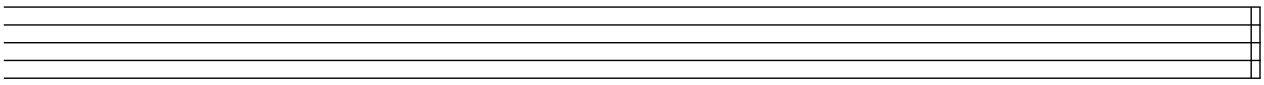

Draw a treble clef at the beginning of the staff. Then draw the notes indicated. If a note can be written on more than one place on the staff, choose one.

G E B C D B A C D F

4. Complete the following worksheet

The Staff - Bass Clef

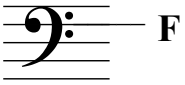

The bass clef (also known as F clef) looks like this:

The bass clef gives a landmark on the note F on the 4th line of the bass staff.

To draw the bass clef, draw:

a black dot

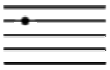

a curve

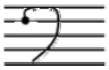

two dots

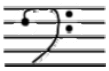

Notes are named after the first seven letters of the alphabet (A through G).

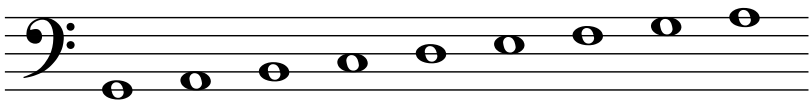

G A B C D E F G A

1.

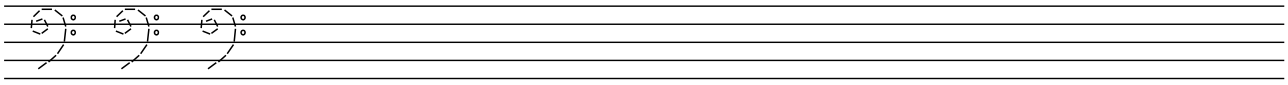

Try dawing the bass clef sign by tracing over the dotted lines. Then draw five more of your own.

2.

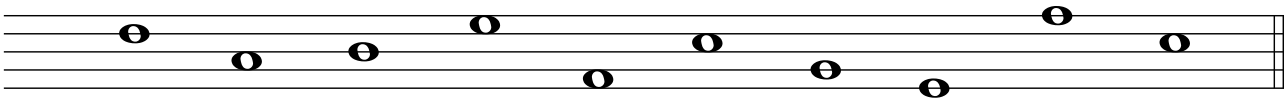

Draw a bass clef at the beginning of the staff. Then write the letter names of each note.

___ ___ ___ ___ ___ ___ ___ ___ ___ ___

3.

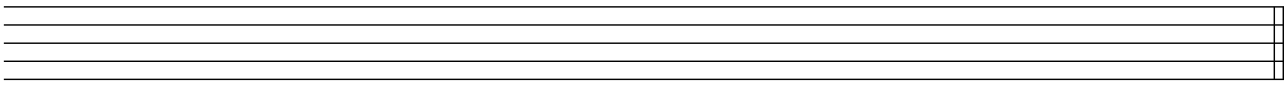

Draw a treble clef at the beginning of the staff. Then draw the notes indicated. If a note can be written on more than one place on the staff, choose one.

F G A D F C B G D E

MUSIC TERMS

Name _____

Define the following terms.

1. Treble Clef _____
2. Staff _____
3. Bass Clef _____
4. Repeat Sign _____
5. Forte _____
6. Whole Note _____
7. Quarter Note _____
8. Piano _____
9. Half Note _____
10. Double Barline _____
11. Grand Staff _____
12. Barline _____

Copyright © 2016 Melody Payne

IDENTIFYING INTERVALS

Directions: Complete each interval by drawing a whole note. Then, identify each note as either a line note or a space note by labeling each with an "L" or an "S".

UNISONS	STEPS	SKIPS

© 2013 Joy Morin | ColorInMyPiano.com

MUSICAL MATH

Name_____

Answer the musical math problems by writing a NUMBER in the box. An example has been done to show you how.

𝅝 − 𝅗𝅥 = 2

𝅗𝅥 − 𝅗𝅥 = ☐

𝅗𝅥. − 𝅗𝅥 = ☐

𝅗𝅥 − ♩ = ☐

𝅝 − ♩ = ☐

𝅝 − 𝅗𝅥. = ☐

𝅗𝅥. − 𝅗𝅥. = ☐

𝅗𝅥. − ♩ = ☐

♩ − ♩ = ☐

𝅝 − 𝅝 = ☐

♩ + 𝅗𝅥. − 𝅗𝅥 + 𝅝 − 𝅗𝅥. + ♩ = ☐

Copyright © 2016 Melody Payne